FICHAS NÚMEROS 1 AL 20

1.

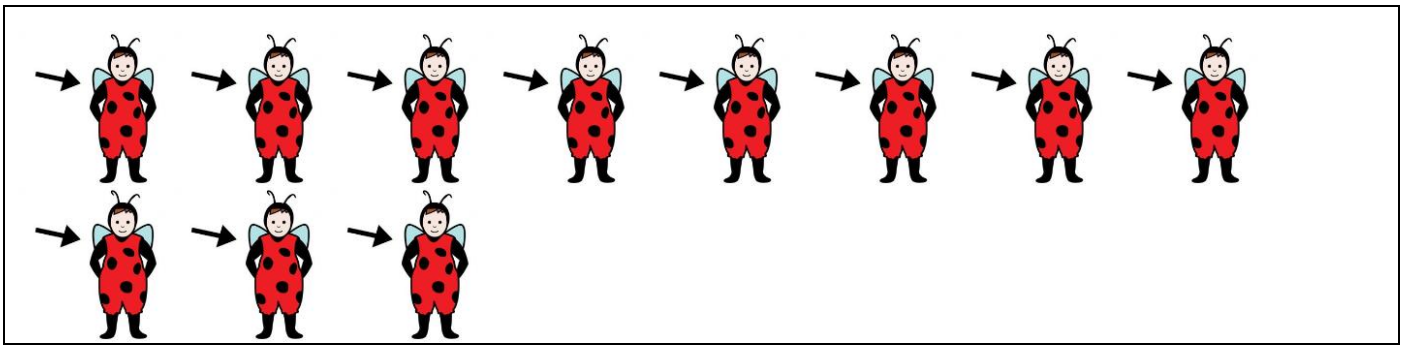

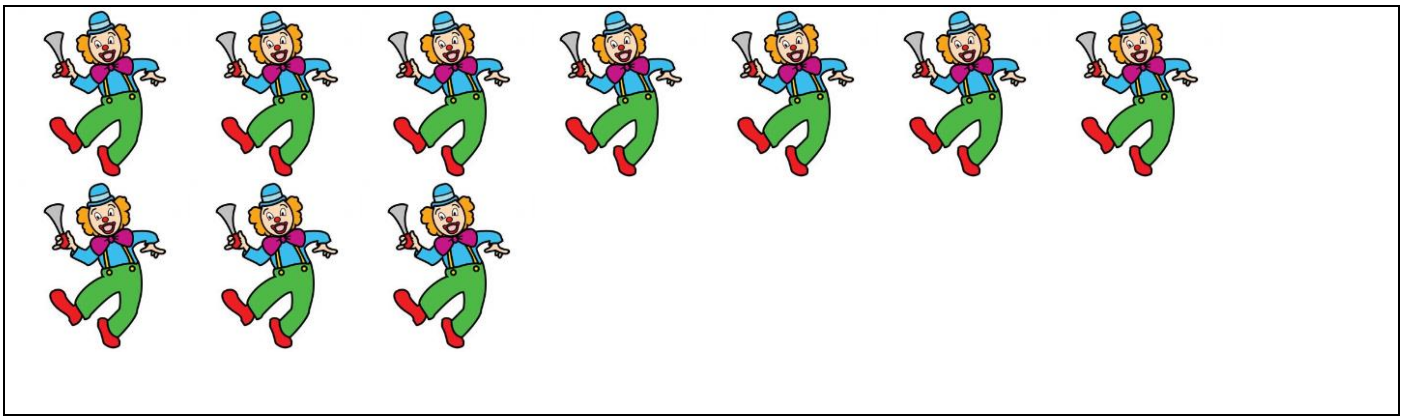

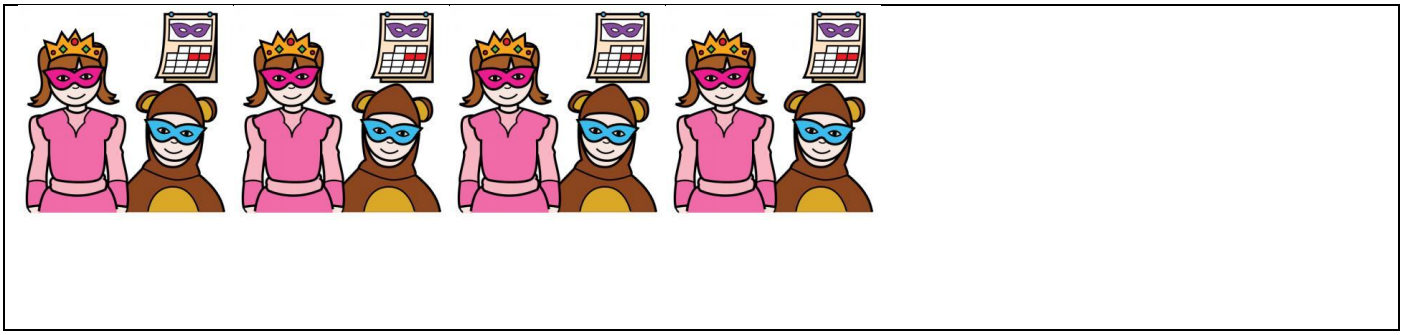

Cuenta y escribe el número:

2.- Escribe estos números:

Pictogramas: Sergio Palao **Procedencia:** http://catedu.es/arasaac/ **Licencia:** CC (BY-NC-SA)
Autora: Alicia Aroca Guijarro https://raconetespecial.wordpress.com/

3.- Continúa la serie:

1						

4.- Continúa la serie:

10						

5. Sigue la serie:

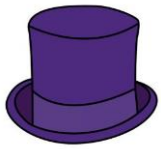	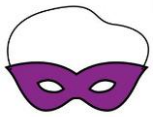				

6. Calcula:

4	7	6
+ 5	+ 3	+ 2
_____	_____	_____

Pictogramas: Sergio Palao **Procedencia:** http://catedu.es/arasaac/ **Licencia:** CC (BY-NC-SA)
Autora: Alicia Aroca Guijarro https://raconetespecial.wordpress.com/